Dlažba 2

Máme základnú plochu.

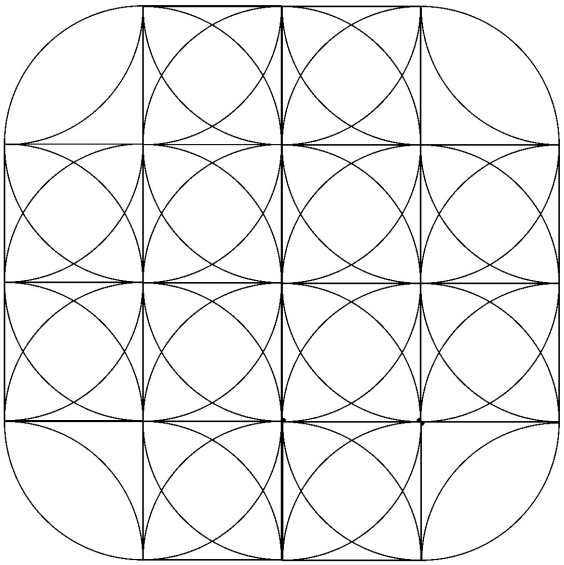

V nej označíme jednotlivé menšie plochy.

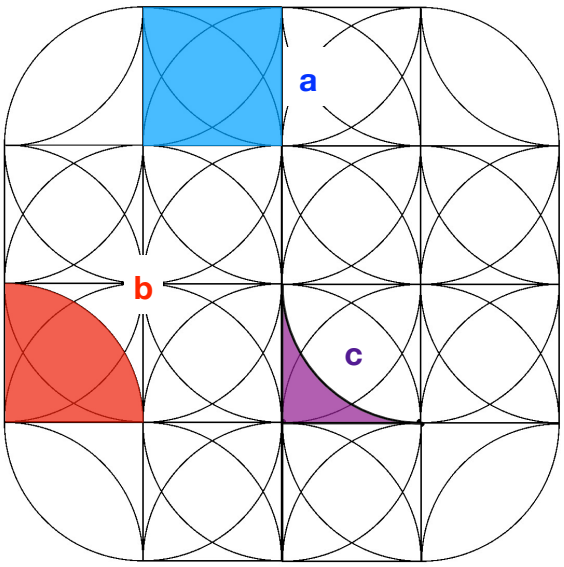

Nižšie sú ukážky, ako sa dajú rôzne plochy zo základnej plochy zapísať pomocou **abc**.

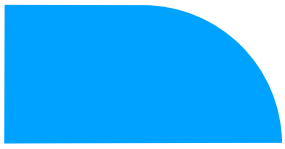

a + b

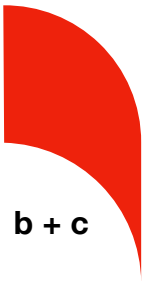

b + c

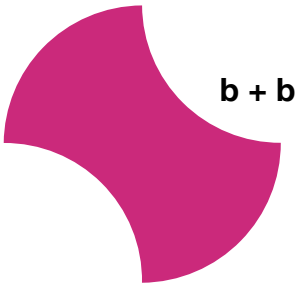

b + b + c + c = 2b + 2c

2 hodiny Pracovná karta 0907

Zapíš nižšie uvedené plochy pomocou **abc**.

1)

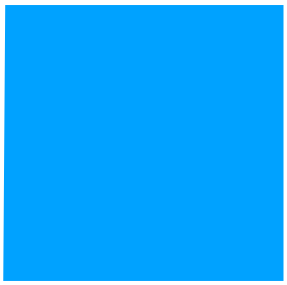

2)

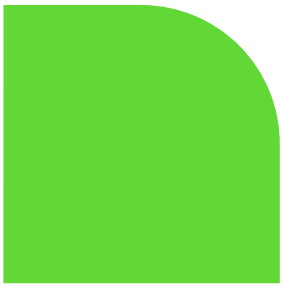

3)

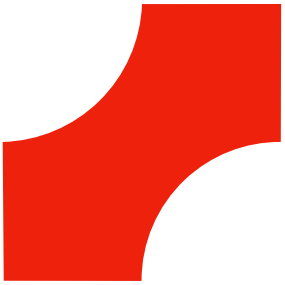

4)

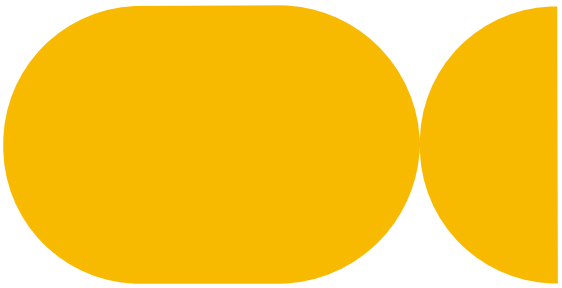

5)

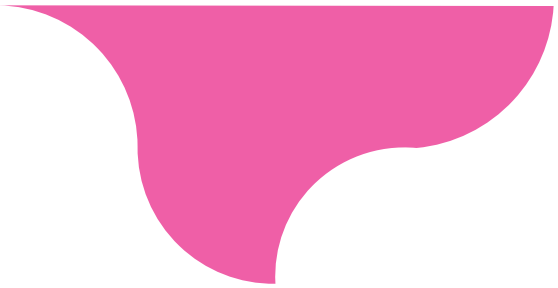

6)

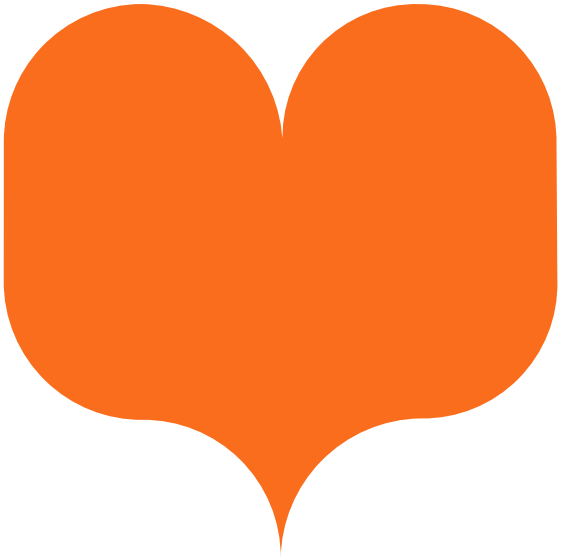

7)

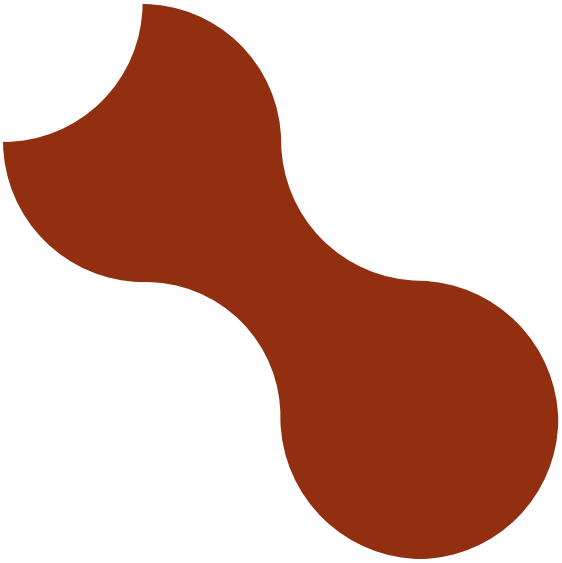

Teraz vymysli nejaké vlastné plochy, zakresli a zapíš ich.